Count with Mouse!

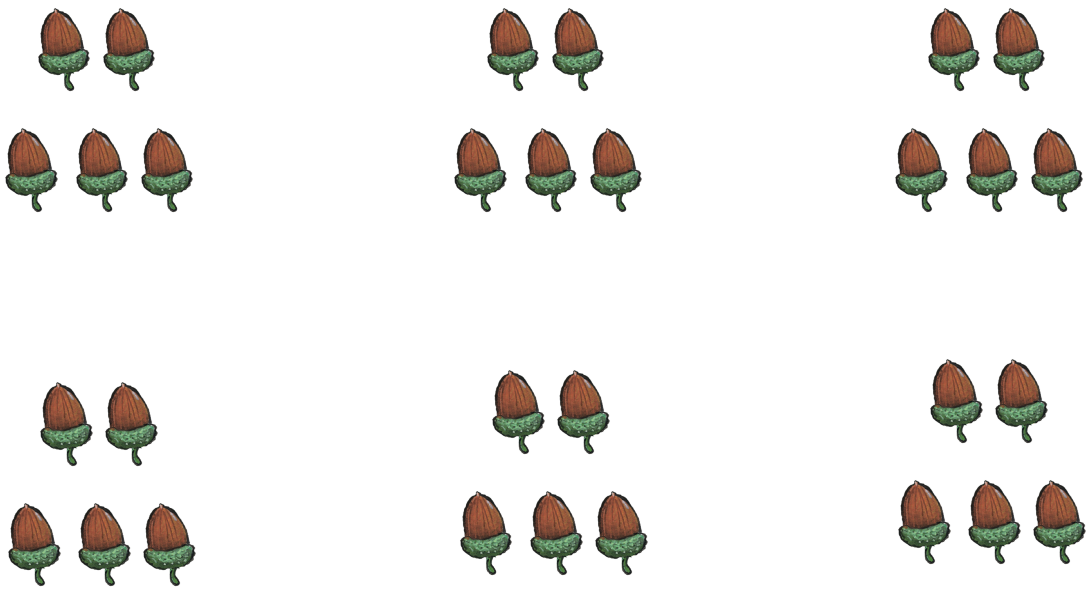

All of Mouse's objects are stored in groups of five,
can you count them in groups to find how many there are?

Answers could be
5, 10 , 15, 20, 25, 30, 35, 40, 45 or 50!

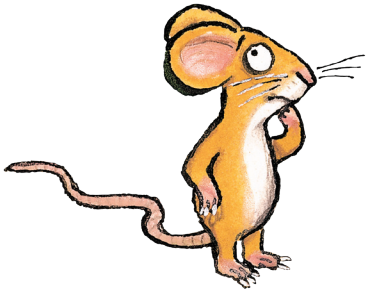

How many acorns?

© 1999 & TM J Donaldson & A Scheffler.
Licensed by Magic Light Pictures Ltd.

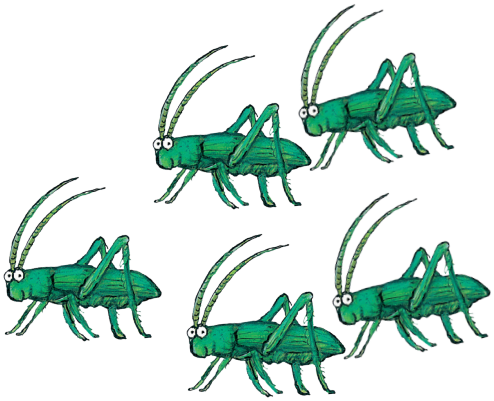

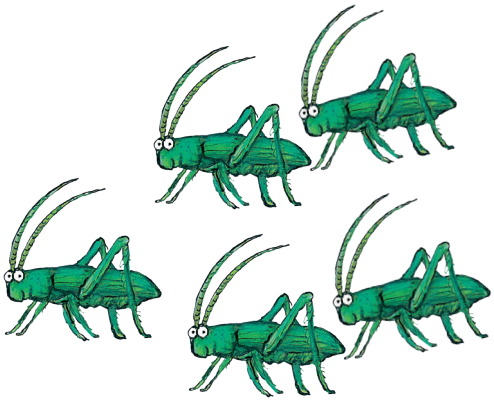

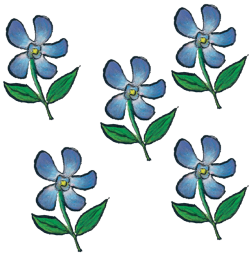

How many grasshoppers?

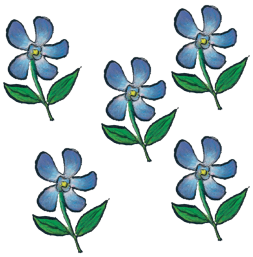

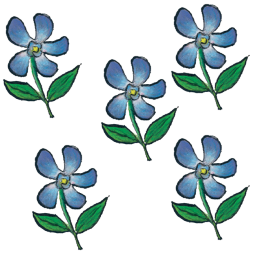

How many flowers?

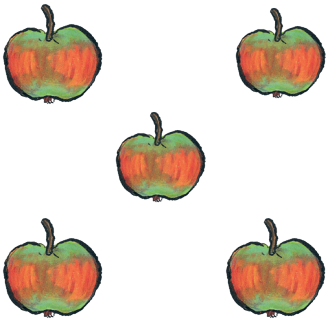

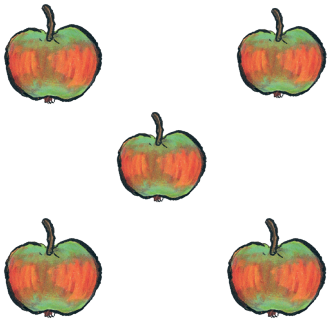

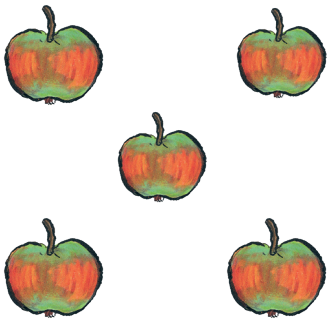

How many apples?

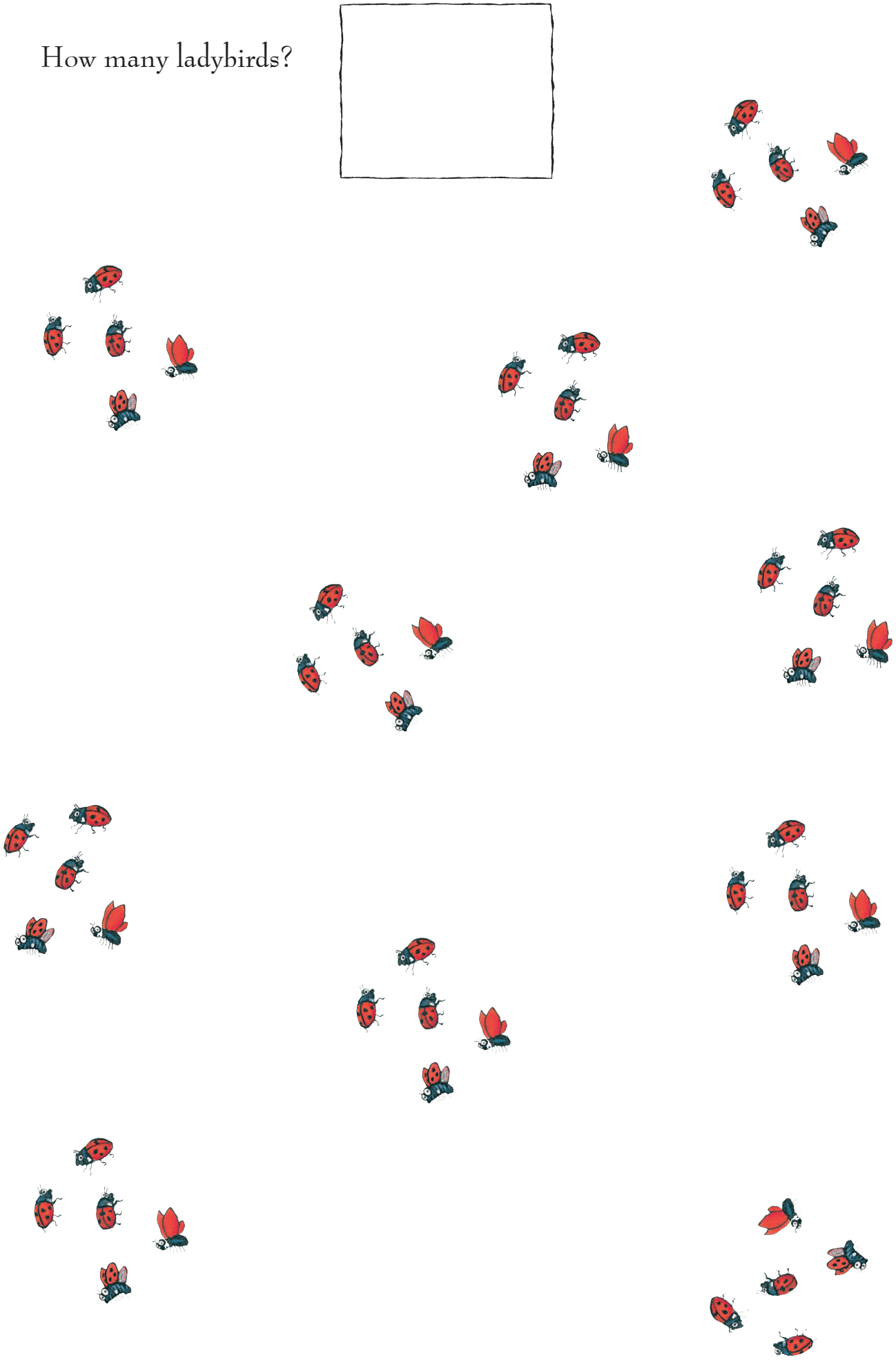

How many ladybirds?

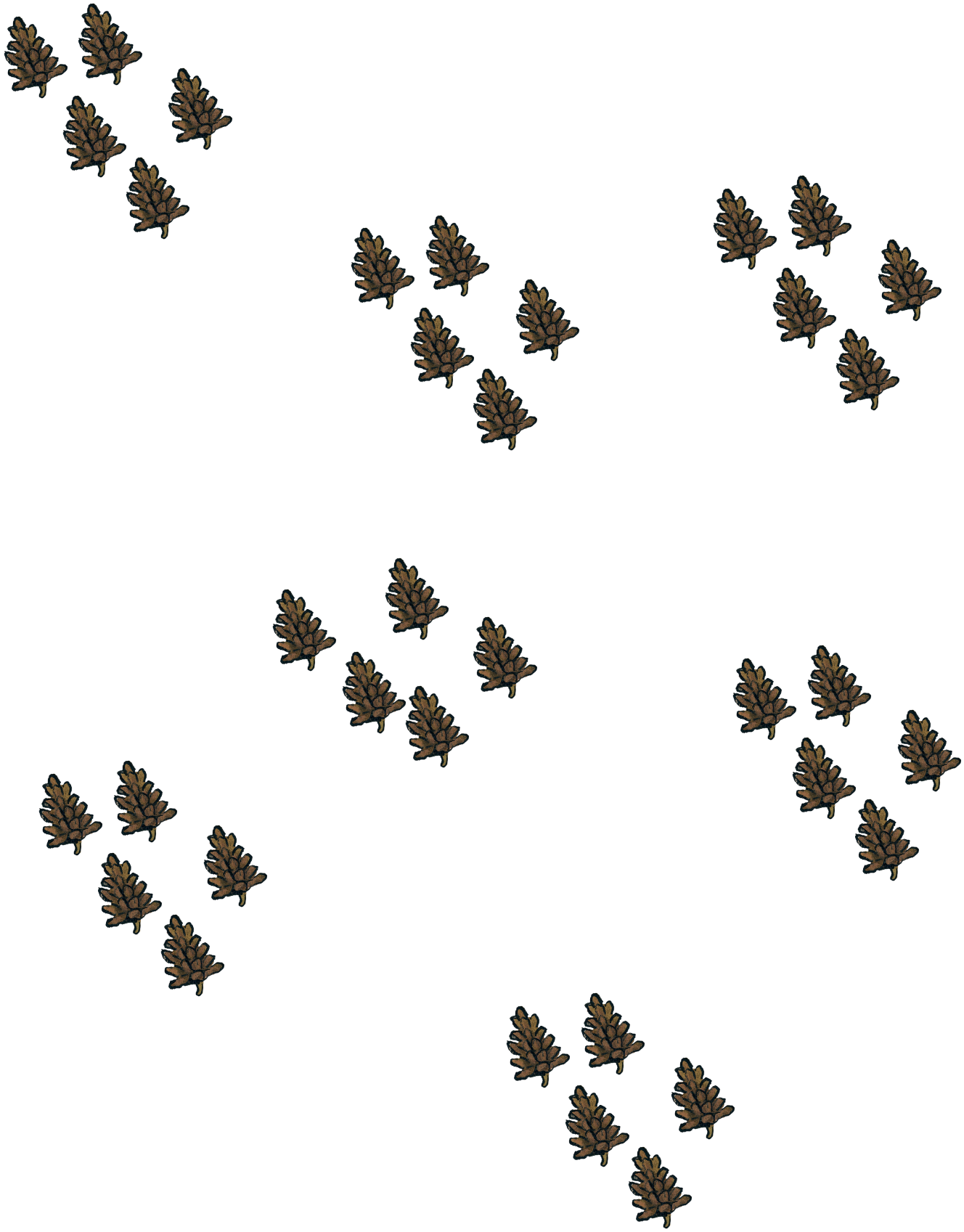

How many pinecones?

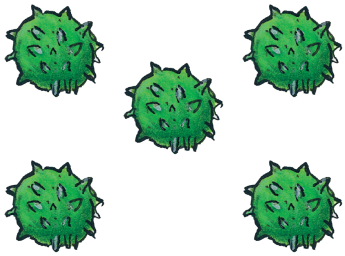

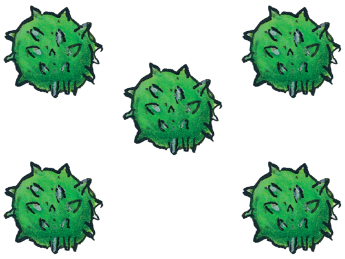

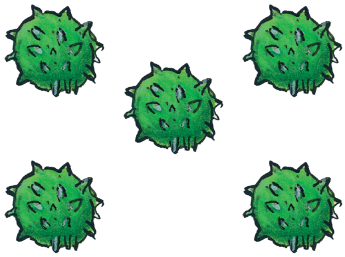

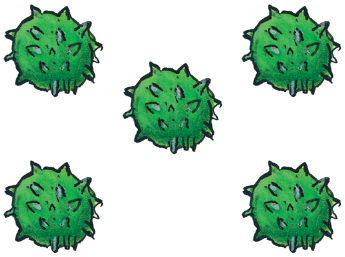

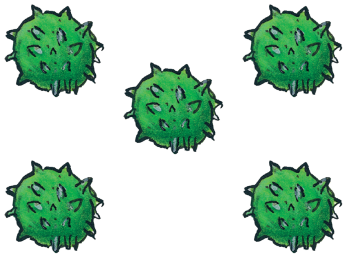

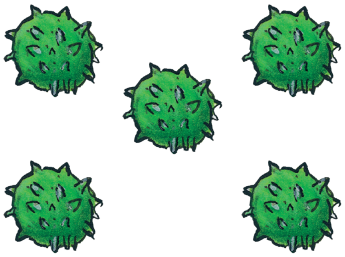

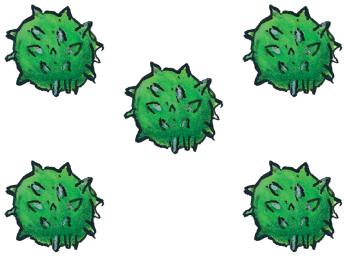

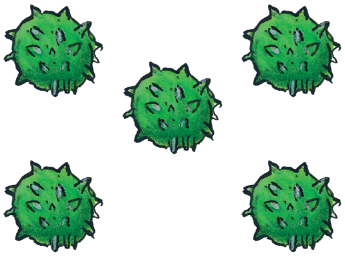

How many conkers?

© 1999 & TM J Donaldson & A Scheffler.
Licensed by Magic Light Pictures Ltd.